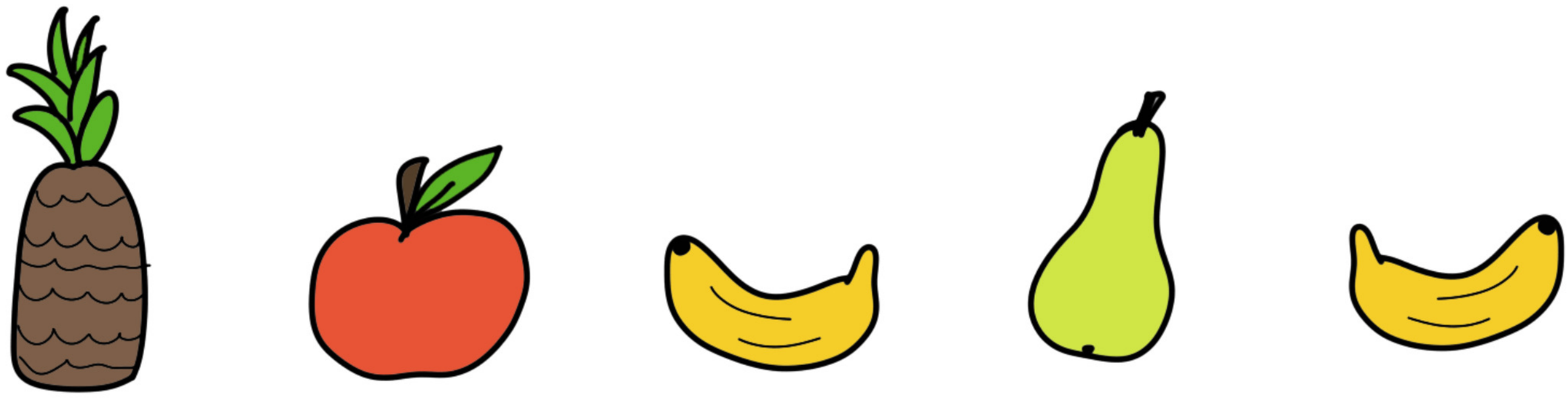

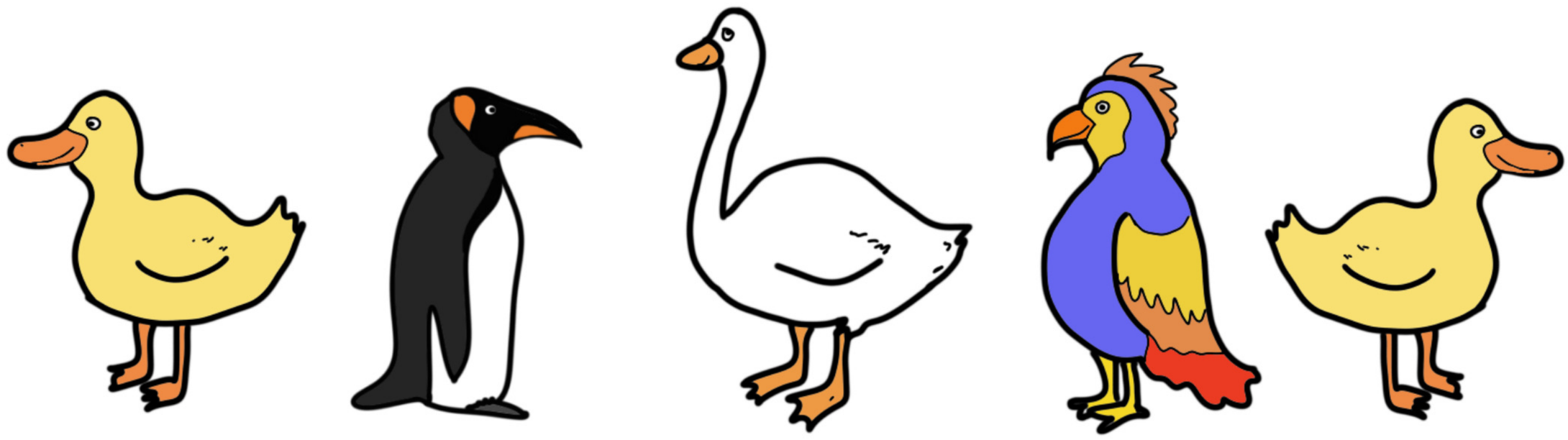

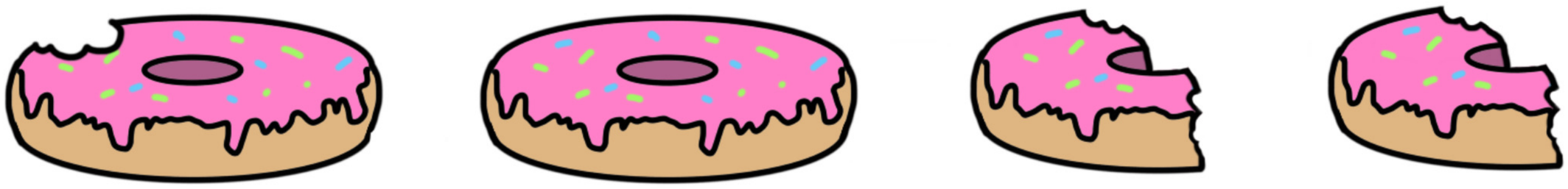

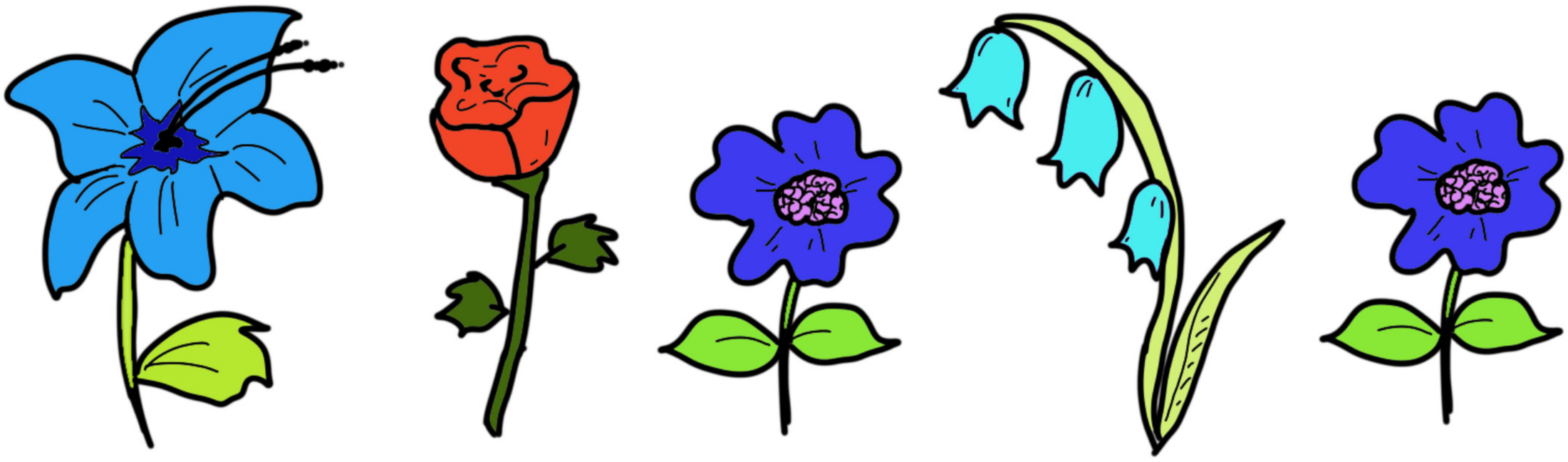

Etsi samanlaiset.

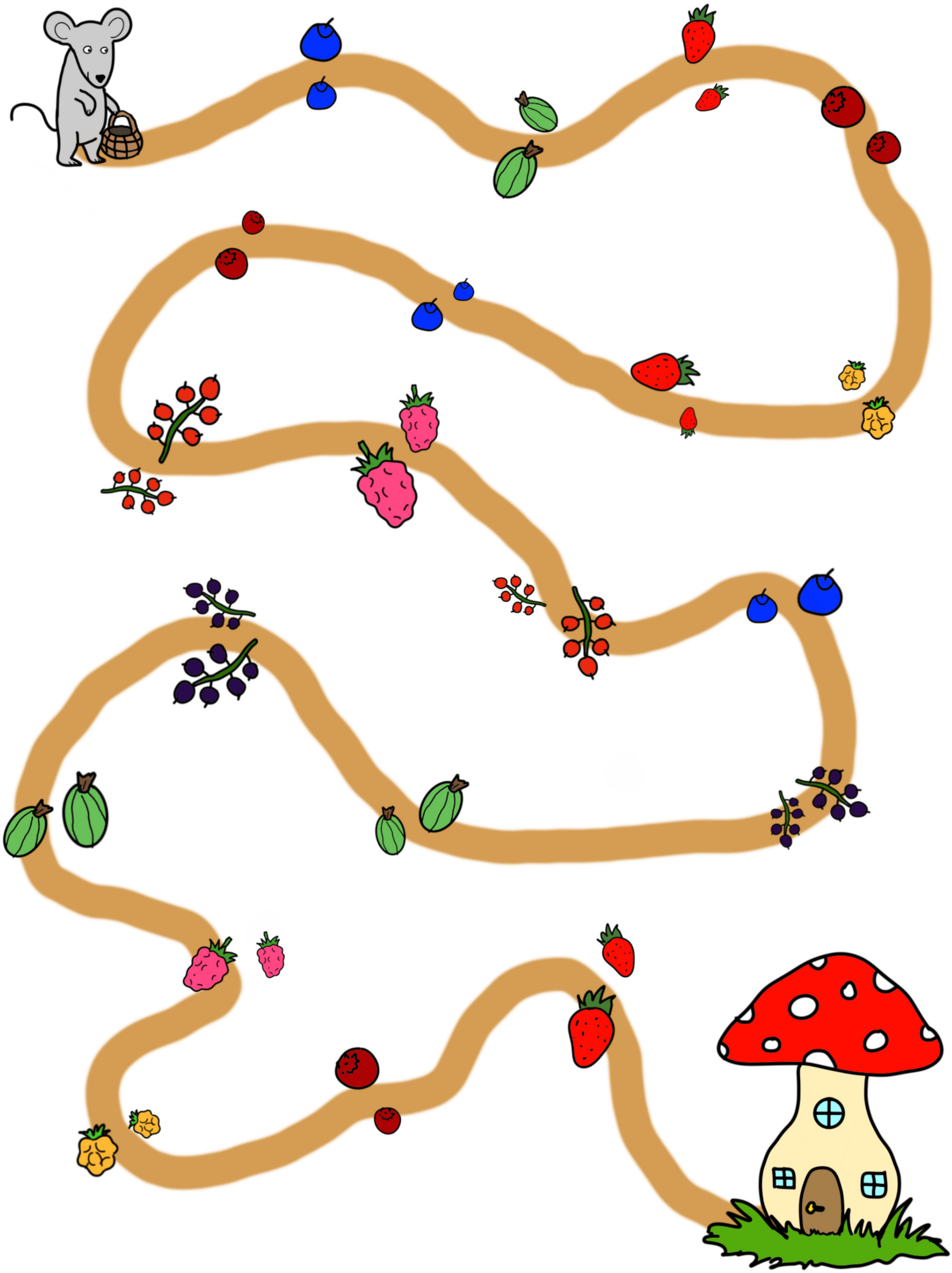

Hiiri haluaa poimia matkan varrelta pienemmät marjat.
Kulje reitti kotiin ja ympyröi pienemmät marjat.

Kummassa on enemmän?

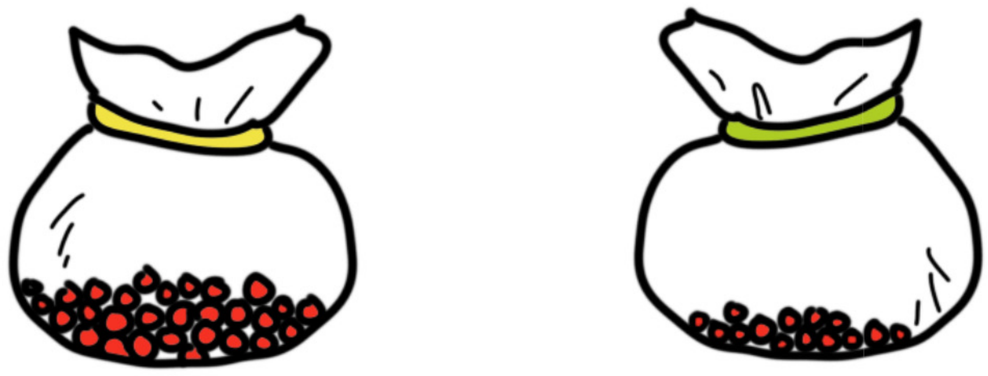

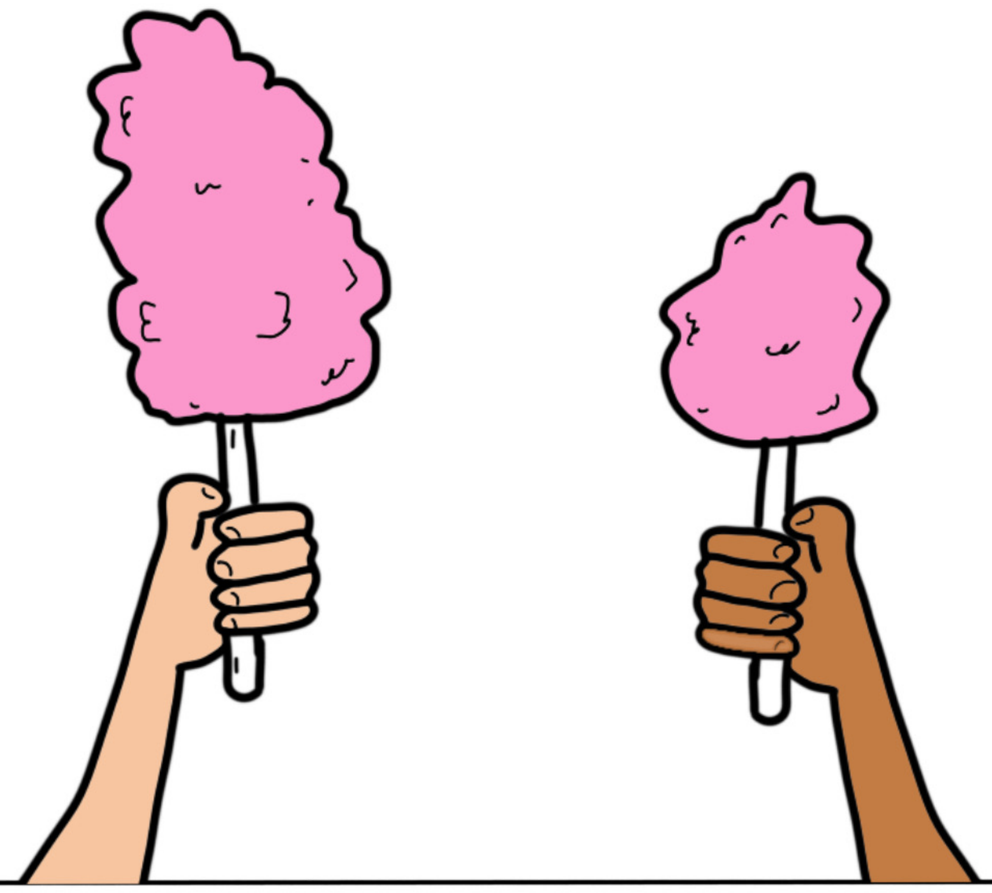

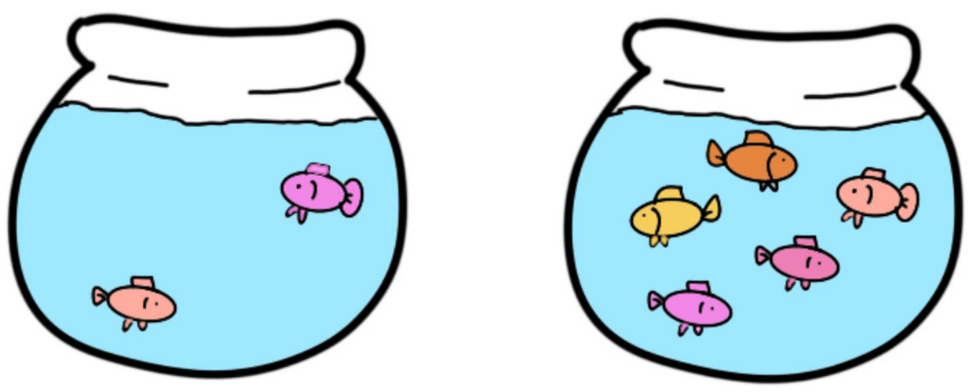

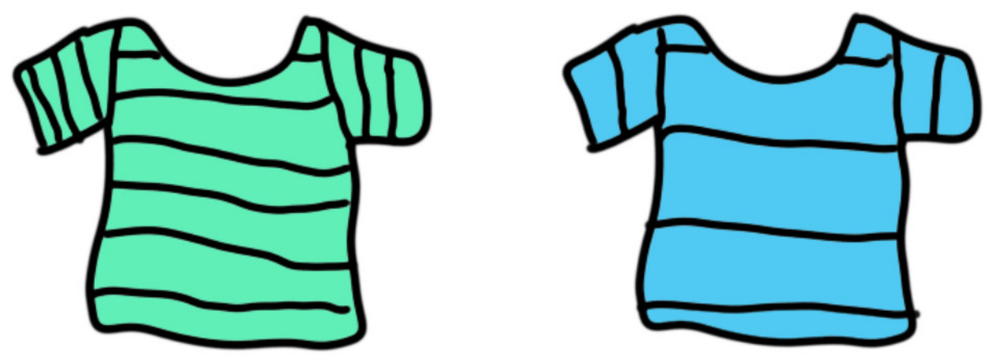

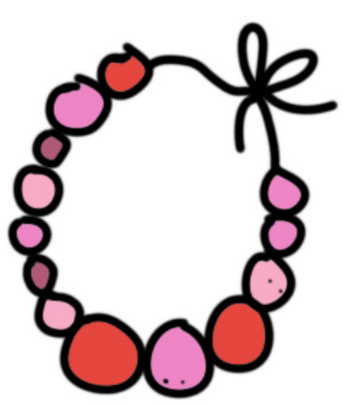

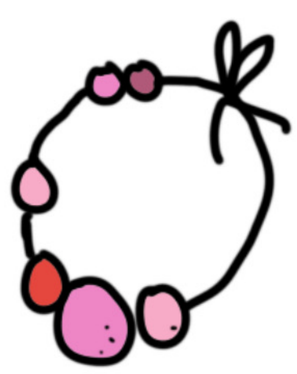

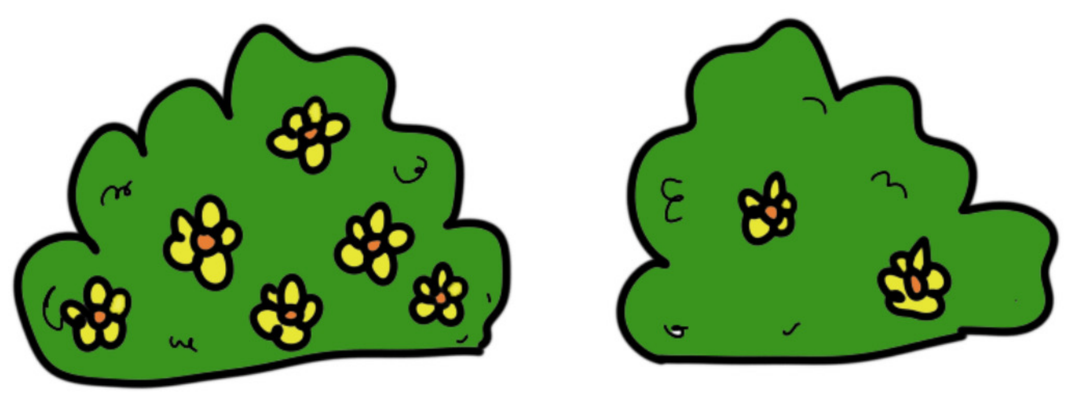

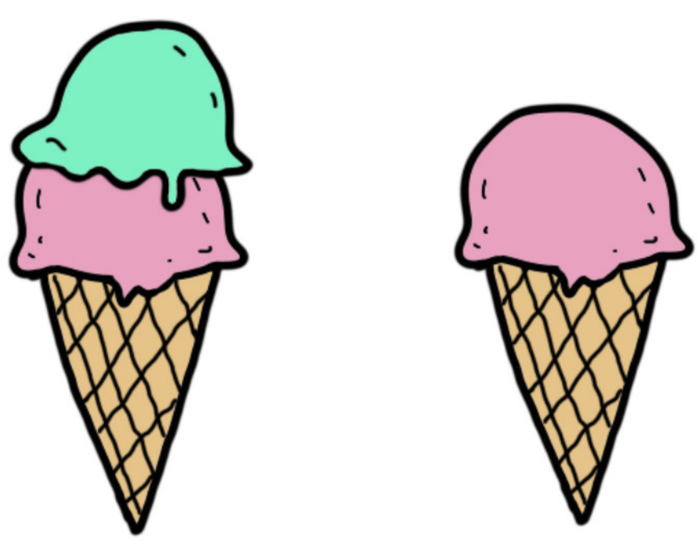

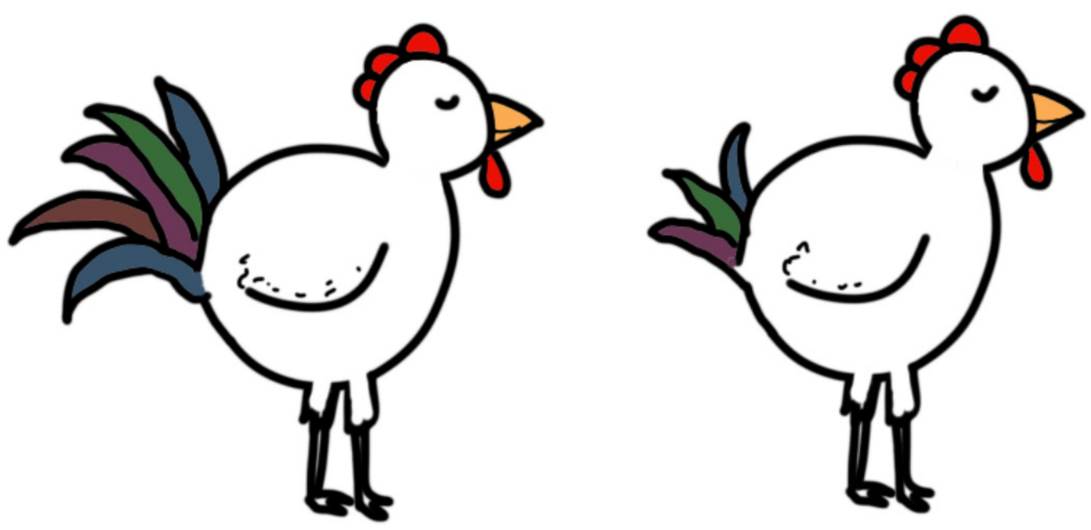

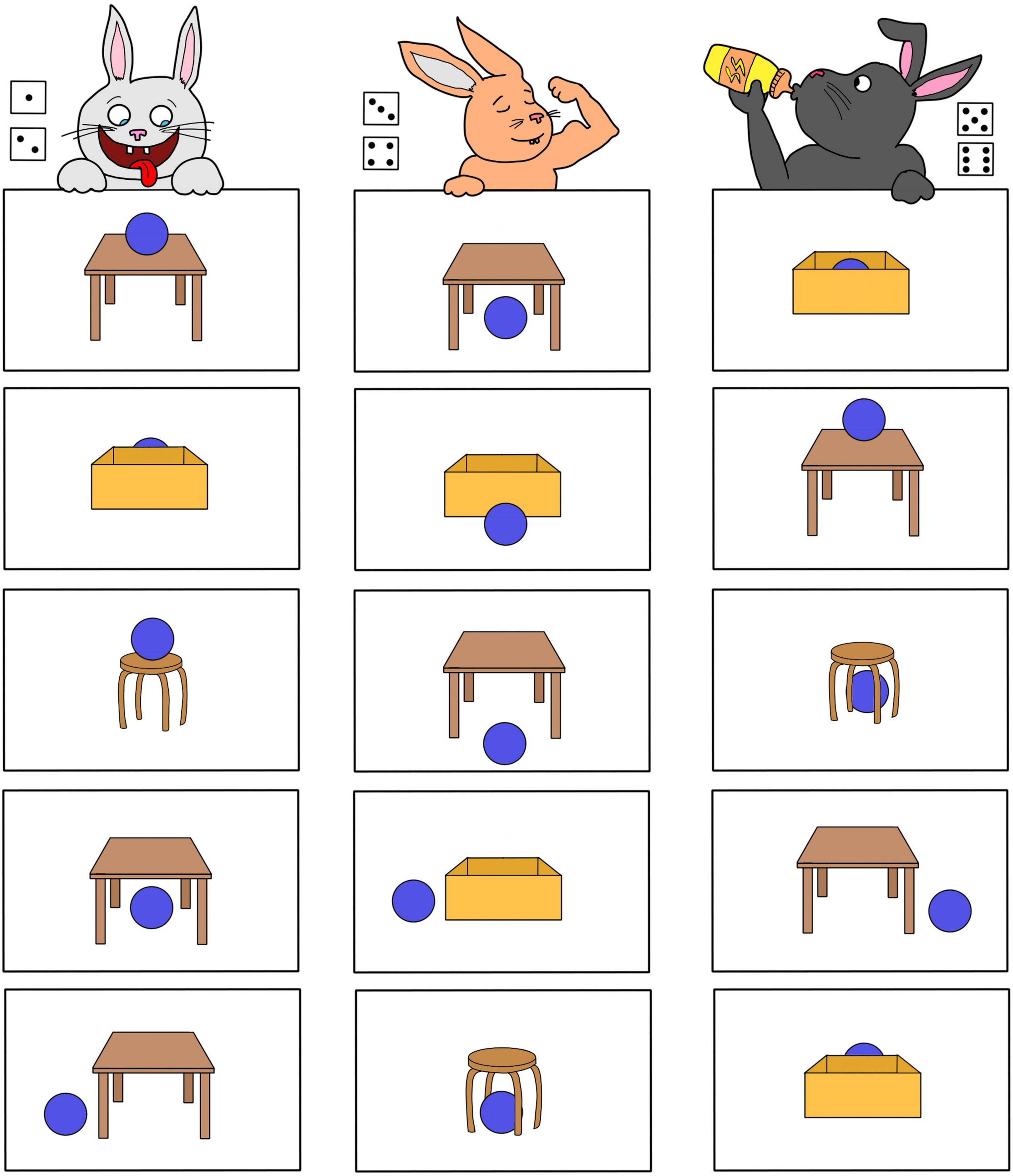

Kuka jäniksistä ehtii ensimmäisenä porkkanan luokse? Harmaa jänis liikkuu yhden askeleen nopan luvuilla 1 ja 2. Oranssi jänis liikkuu yhden askeleen luvuilla 3 ja 4. Musta jänis liikkuu yhden askeleen luvuilla 5 ja 6. Kerro jokaisessa ruudussa, missä pallo on.

Rietta P. HLS-Fondo